LO: Recognise that tenths arise from dividing an object into 10 equal parts

Representation	Words	Fraction
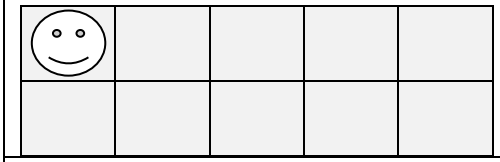		$\frac{1}{10}$
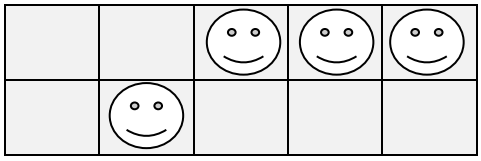	Four tenths	
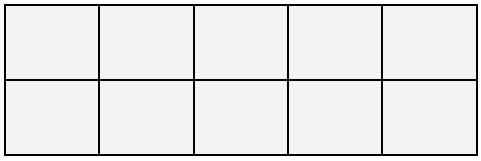	Nine tenths	
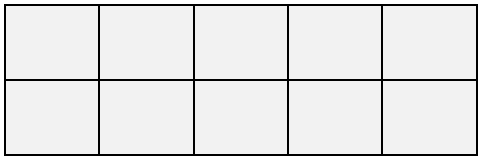		$\frac{7}{10}$
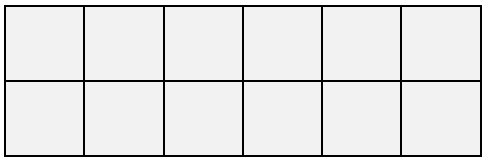	Two tenths	
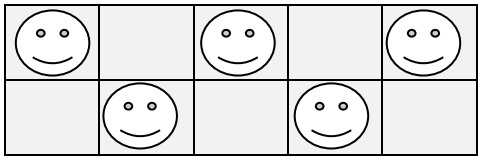		
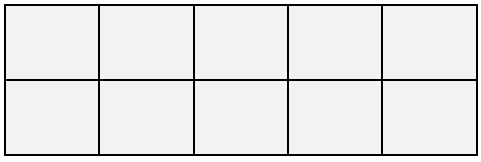	Ten tenths	